Bean Counting!

Harry the Bean

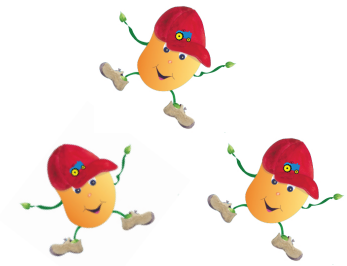

+

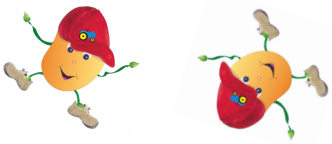

=

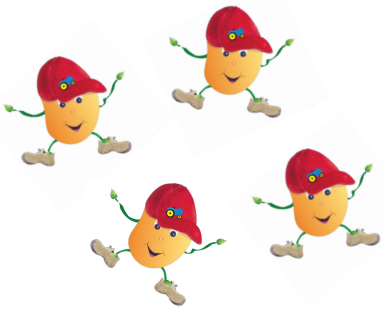

+

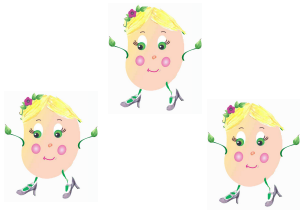

=

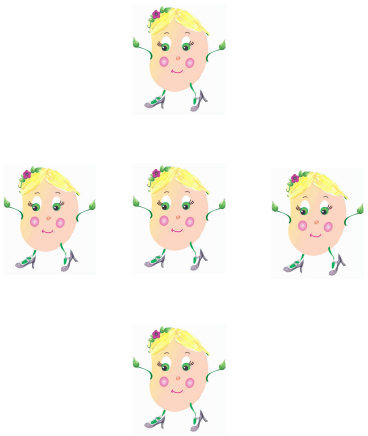

+

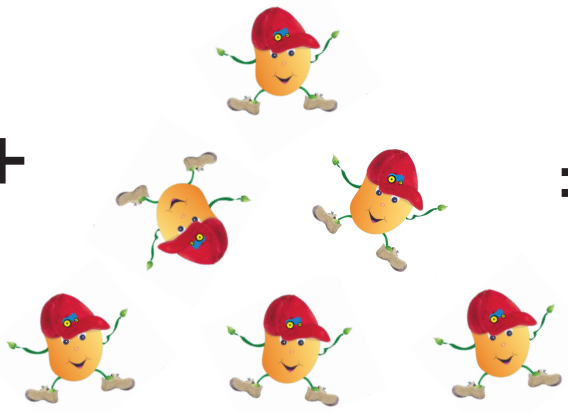

=

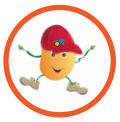

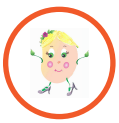

How many Harry beans are there altogether?

How many Erica beans are there altogether?

Are there more Harry or Erica beans?

www.harrythebean.co.uk

© Harry the Bean - Ali Sweeting. All rights reserved 2013